Level C Sample General Ability Questions (suitable for 9-10 year-olds)

1. What doesn't belong?

hinder	aid	help	assist	rescue
(a)	(b)	(c)	(d)	(e)

2.

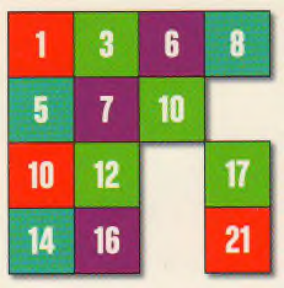

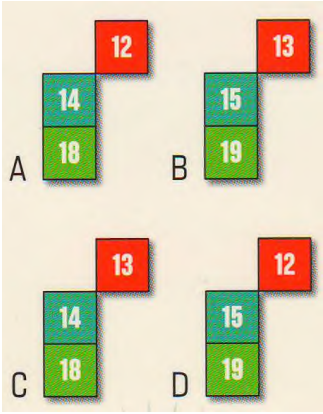

Which is the missing section?

3. Choose the picture that belongs in the empty box.

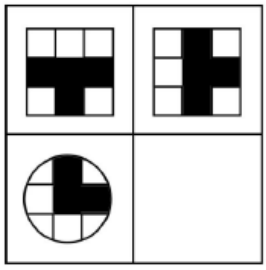

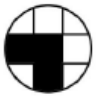
(a)

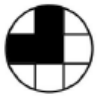
(b)

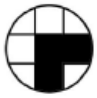
(c)

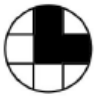
(d)

4. Choose the most logical explanation for each statement provided.

Joe watched the movie just before bed and now he can't sleep and is sorry he chose to watch it.

a) Joe stayed up too late.

b) Joe is scared.

c) Joe is nervous.

d) Joe is uncomfortable.

5.

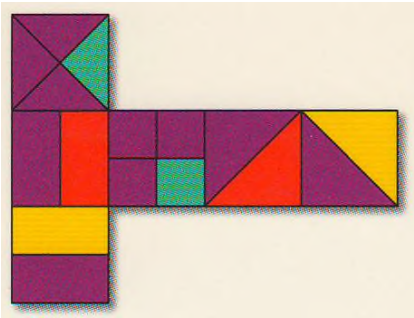

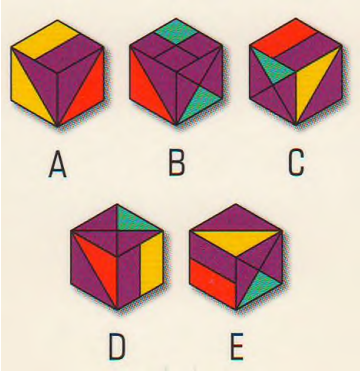

Which of the following cube **can** be produced when the cardboard on your left is folded?

6. Give the missing groups of letters or numbers in each sequence.

a) 15m 18p 21s 24v _____ _____

7. Which number comes next in this series?

15 18 33 51 ?

84	93	94	104
(a)	(c)	(d)	(e)

8. Tap A can fill up a tank in 3 minutes while Tap B can fill the same tank in 6 minutes. If both taps are turned on at the same time, how long will it take to fill up the tank?

9.

	Add ONE letter to make a new word
1. stars	
2. power	
3. word	

10.

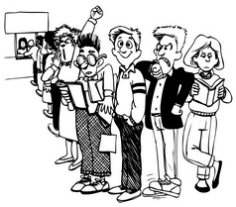

A woman sells consecutively numbered tickets from a roll of tickets. The first number she sells is 0234 and the last ticket she sells is 0436.

(a) How many tickets did she sell? _____

(b) If she had sold 300 tickets, what would have been the number of the next ticket NOT sold? _____

11.

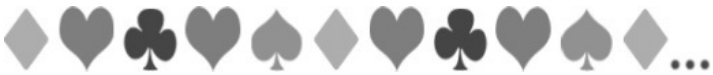

What would be the 168th symbol in this pattern?

(A) 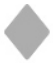

(B) 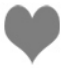

(C) 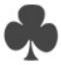

(D) 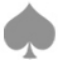